Evaluate - Summative Assessment

.....

Question 1:

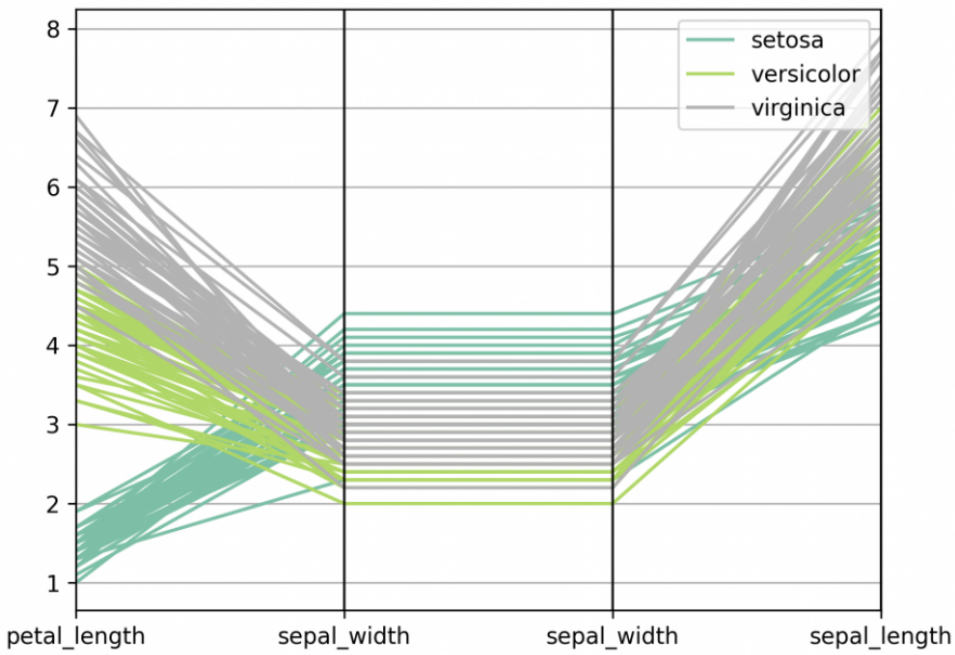

What is wrong with the following parallel coordinates chart?

- ◯ The chart contains repeated axes
- ◯ The chart uses too many colors
- ◯ The chart does not contain a color legend
- ◯ There is nothing wrong with the chart

Question 2:

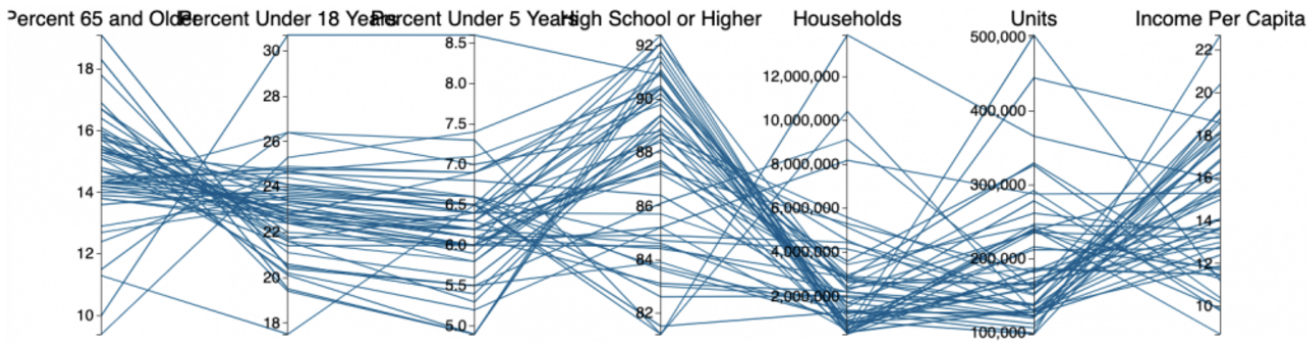

What is wrong with the following parallel coordinates plot?

- ◯ The axis labels are too cluttered and illegible/unreadable
- ◯ The chart does not use color
- ◯ The axis labels are too small
- ◯ The axis labels are the wrong color
- ◯ The chart is missing the minimum and maximum values on the axes

Question 3:

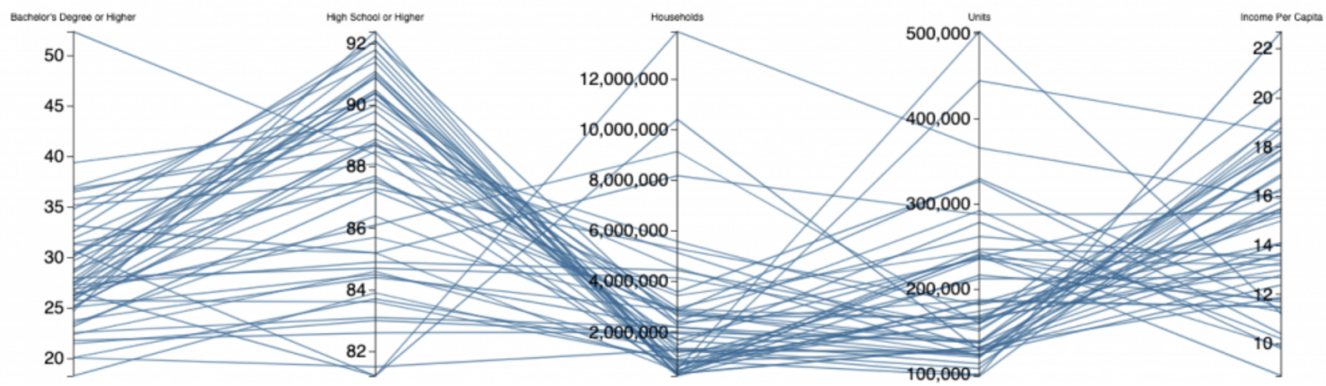

What is wrong with the following parallel coordinates plot?

- ◯ The axis labels are too small
- ◯ The chart does not use color
- ◯ The data labels on each axis are too small
- ◯ There is nothing wrong with this chart

Question 4:

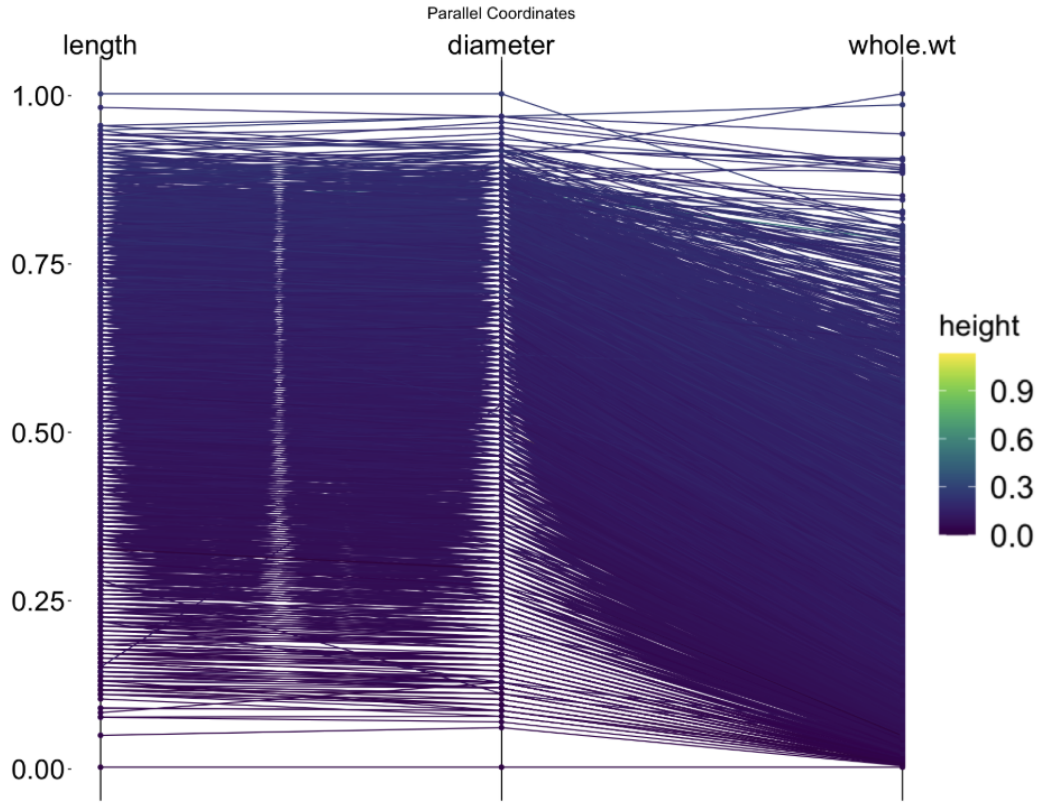

Name one thing wrong with this chart.

- ◯ There is too much data/clutter on this chart
- ◯ The legend is incorrect
- ◯ There are too many variables on this chart
- ◯ There is nothing wrong with this chart

Question 5:

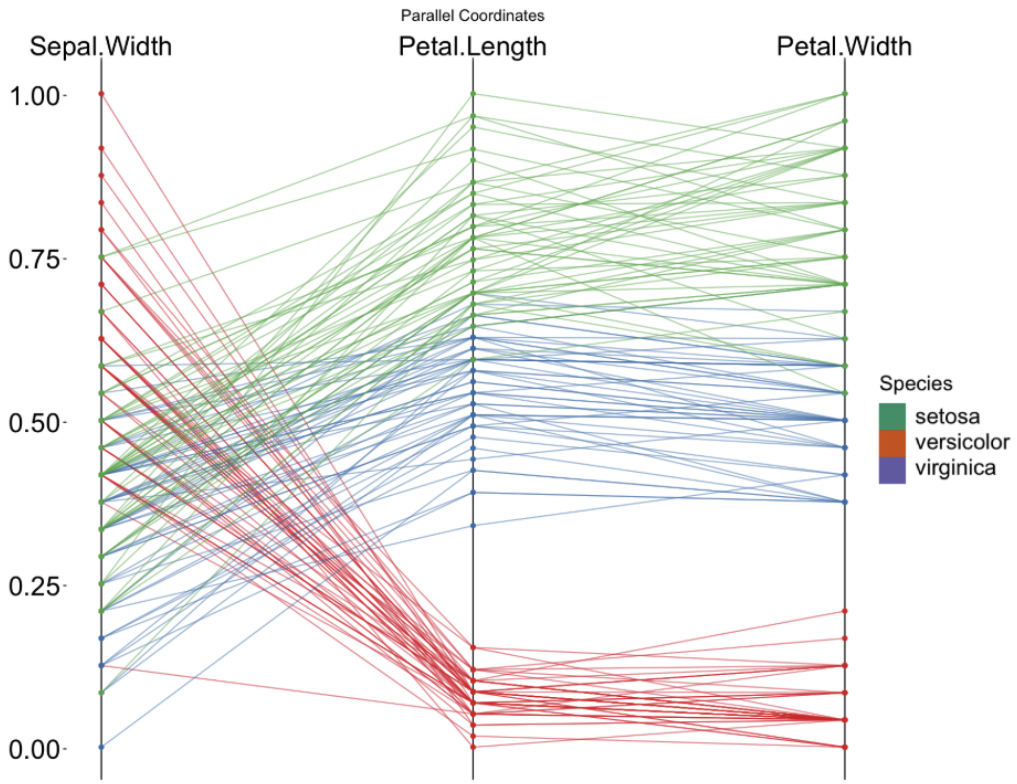

What is wrong with this chart?

- ◯ The color legend is wrong
- ◯ There is too much data on the chart
- ◯ The slope of the edges is too high
- ◯ There is nothing wrong with this chart

Question 6:

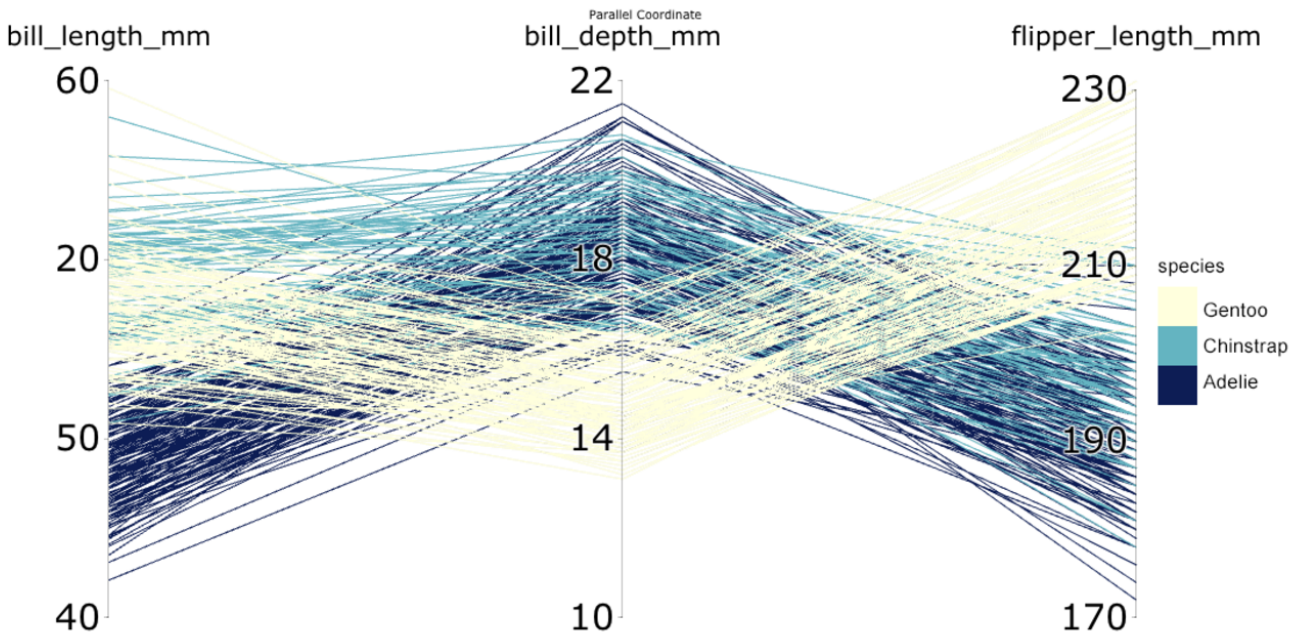

Find the problem with the following chart.

- ◯ The axis labels for one of the axes is not in order
- ◯ There is too much data on this chart
- ◯ This chart has too many colors
- ◯ There is nothing wrong with the chart

Question 7:

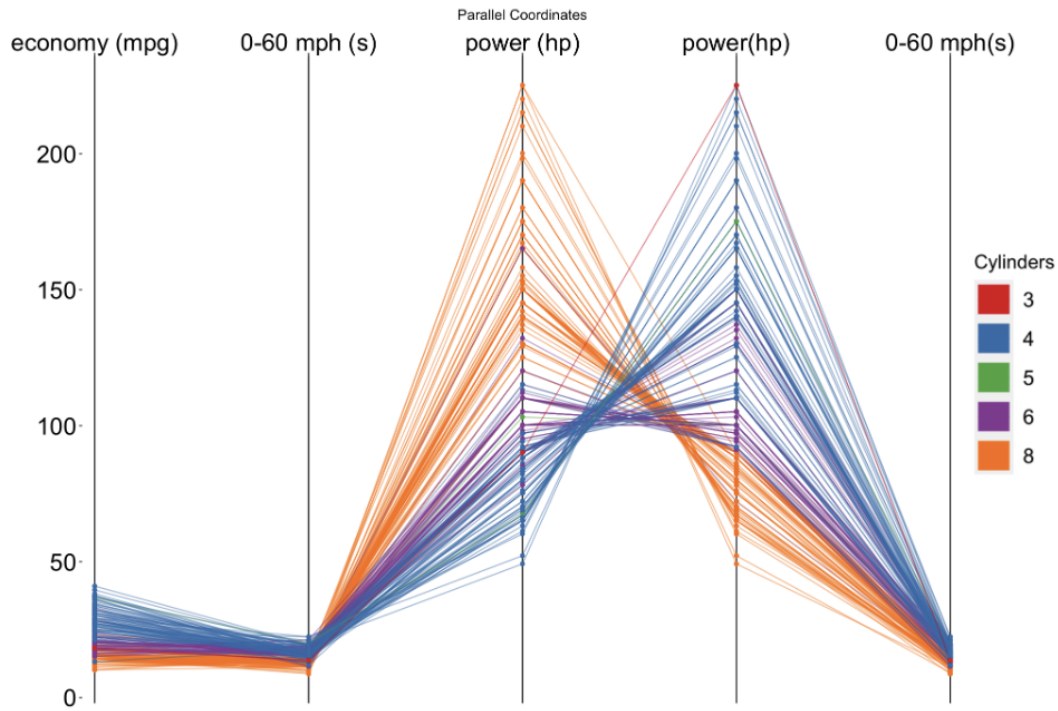

What is wrong with the following parallel coordinates plot?

- ◯ The chart contains repeated axes
- ◯ The chart uses too many colors
- ◯ The chart does not contain a color legend
- ◯ There is nothing wrong with the chart above

Question 8:

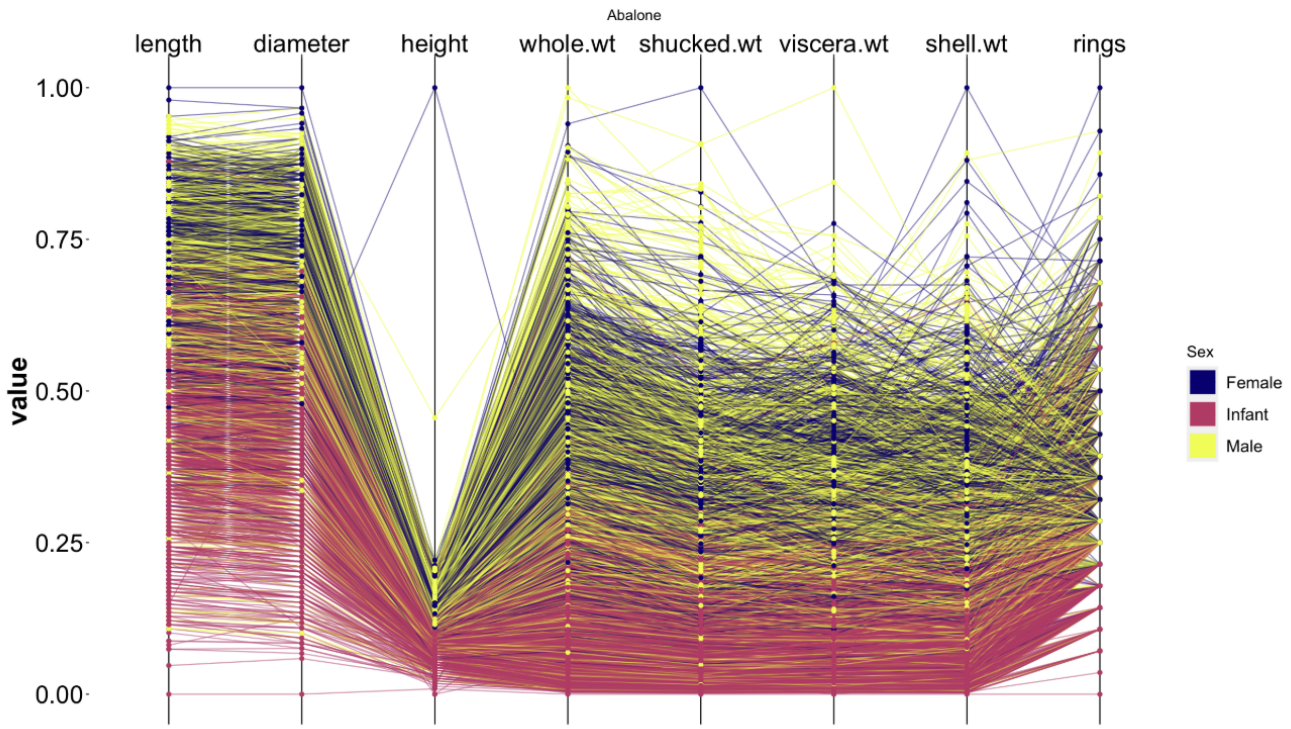

Name one problem with this chart.

- ○ It has too many axes
- ○ There is no color legend
- ○ There are too many colors
- ○ There is no problem with this chart

Question 9:

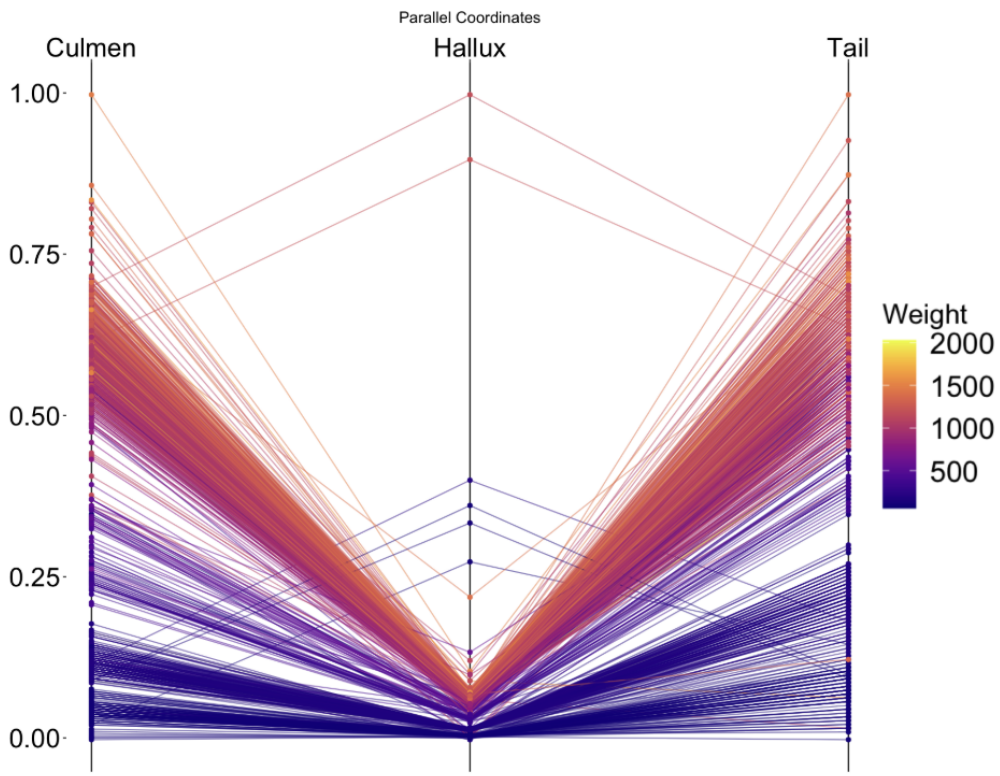

What is missing from this chart?

- ○ The color legend is missing a label
- ○ The legend title is missing
- ○ The axes labels are incomplete
- ○ There is nothing missing in this chart

Question 10:

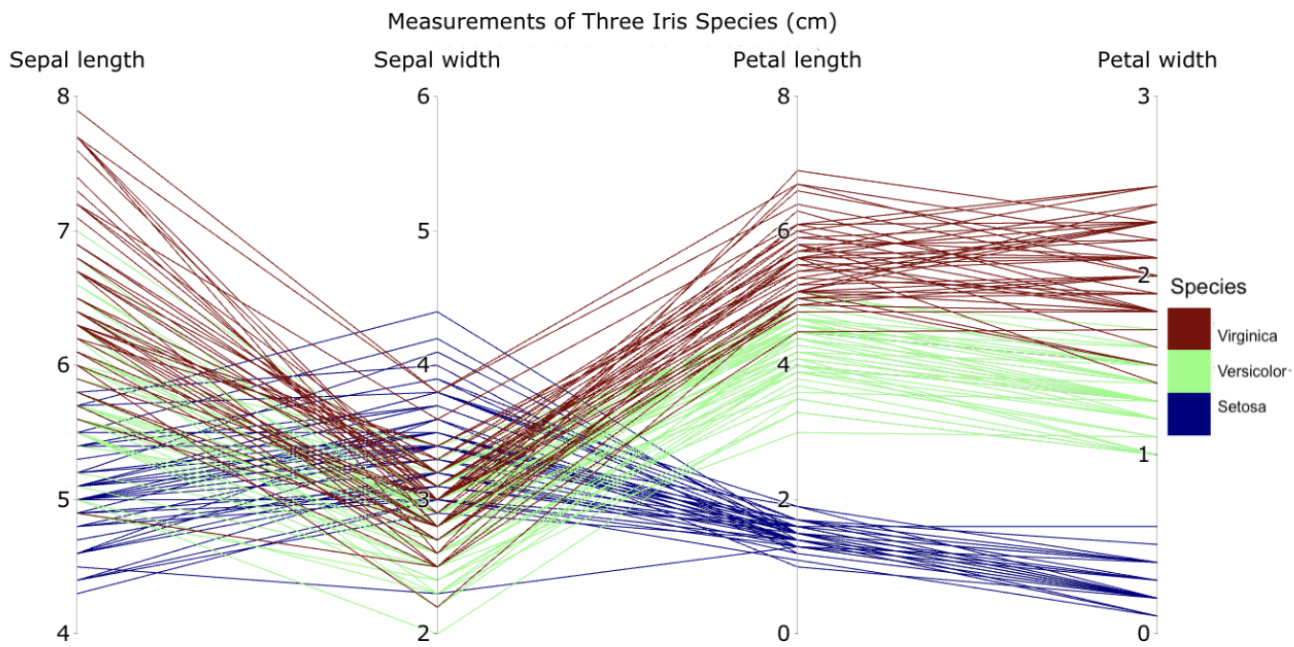

What is missing from this chart?

- ◯ Nothing is wrong with this chart
- ◯ This chart has too many colors
- ◯ One of the axes is flipped compared to the others
- ◯ The legend is incorrect

Question 11:

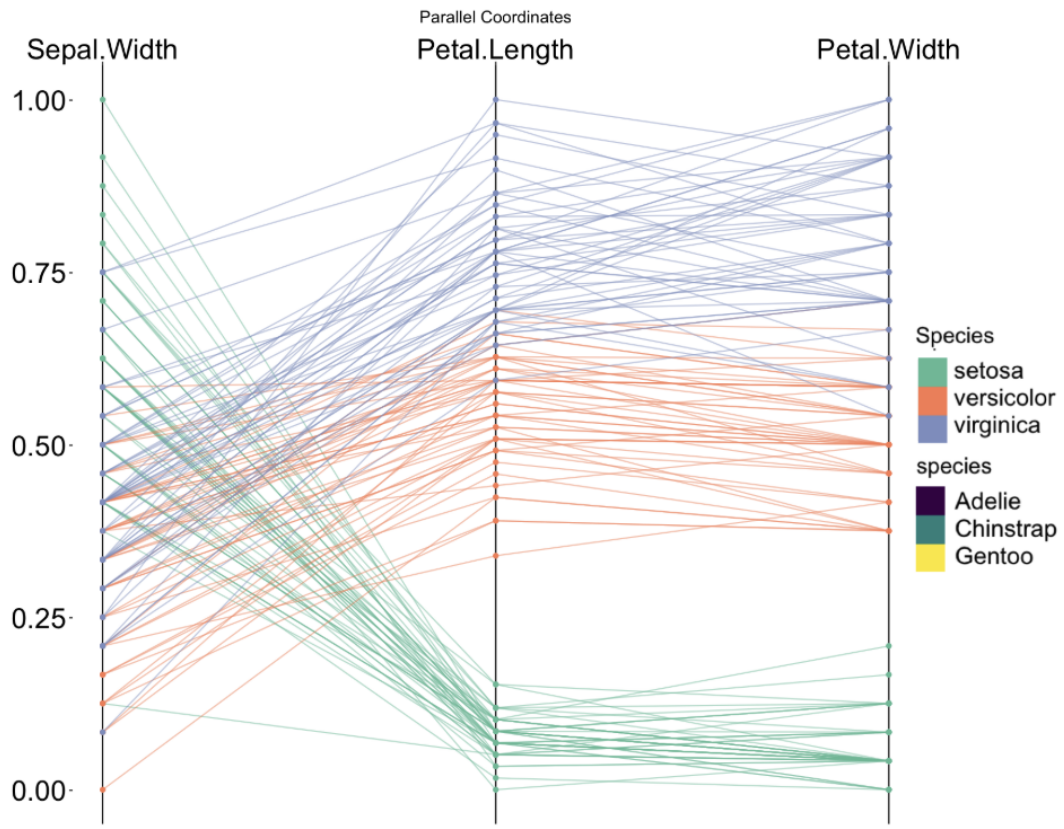

Name one problem with this chart.

- ○ There are too many legends
- ○ The chart is missing one of the axes
- ○ The axis labels are too small
- ○ The slope of the edges is too high

Question 12:

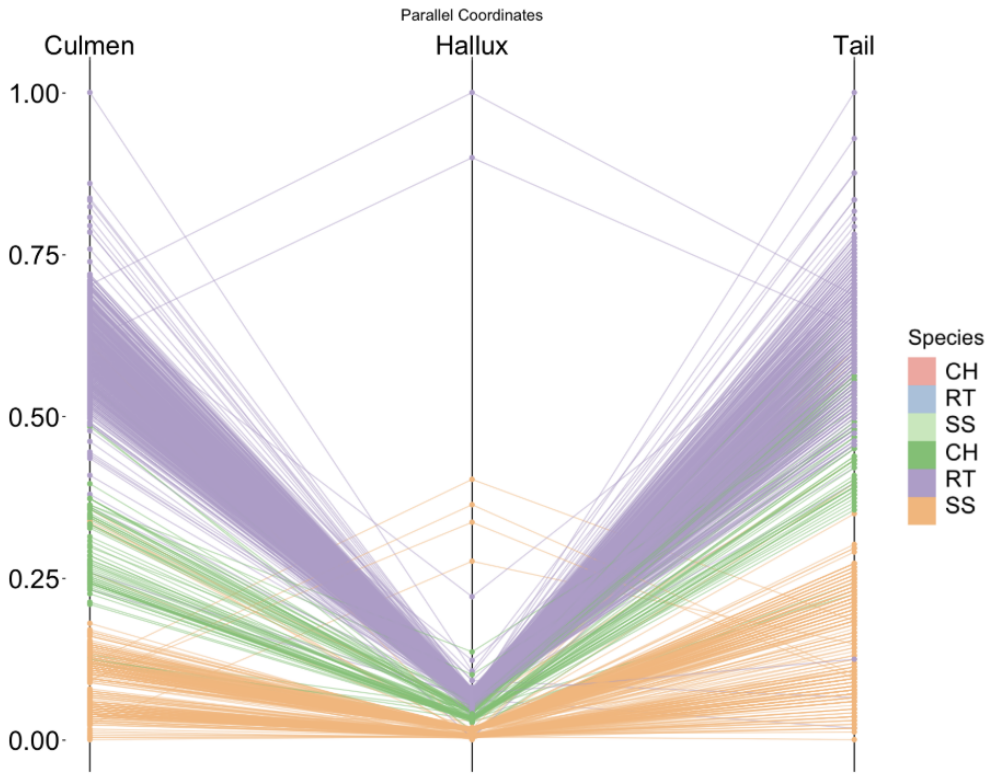

What is wrong with the following parallel coordinates chart?

- ◯ The color legend is repetitive
- ◯ There is too much data on the chart
- ◯ The chart needs a legend
- ◯ There are too many variables in this chart

Question 13:

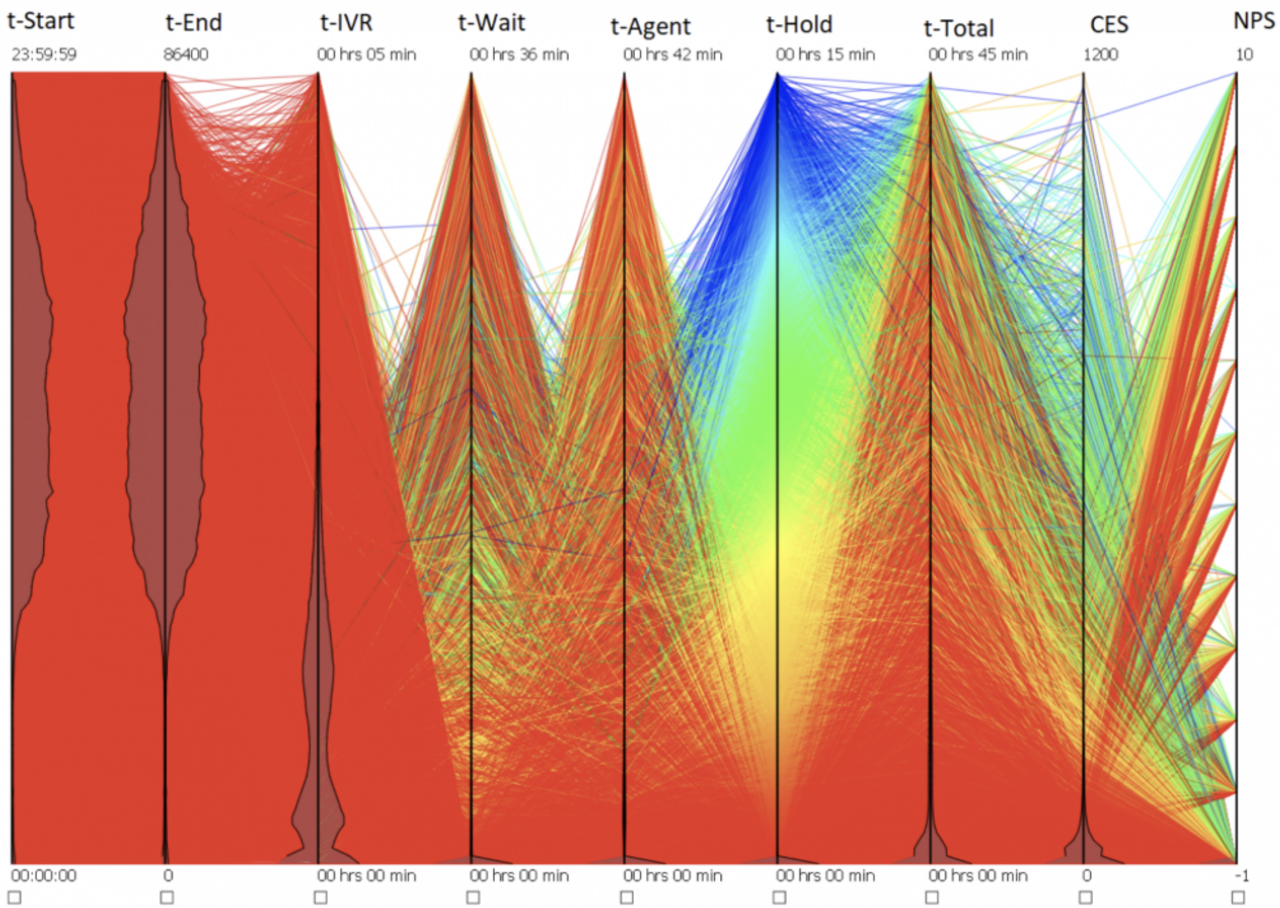

What is wrong with this parallel coordinates chart?

Question 14:

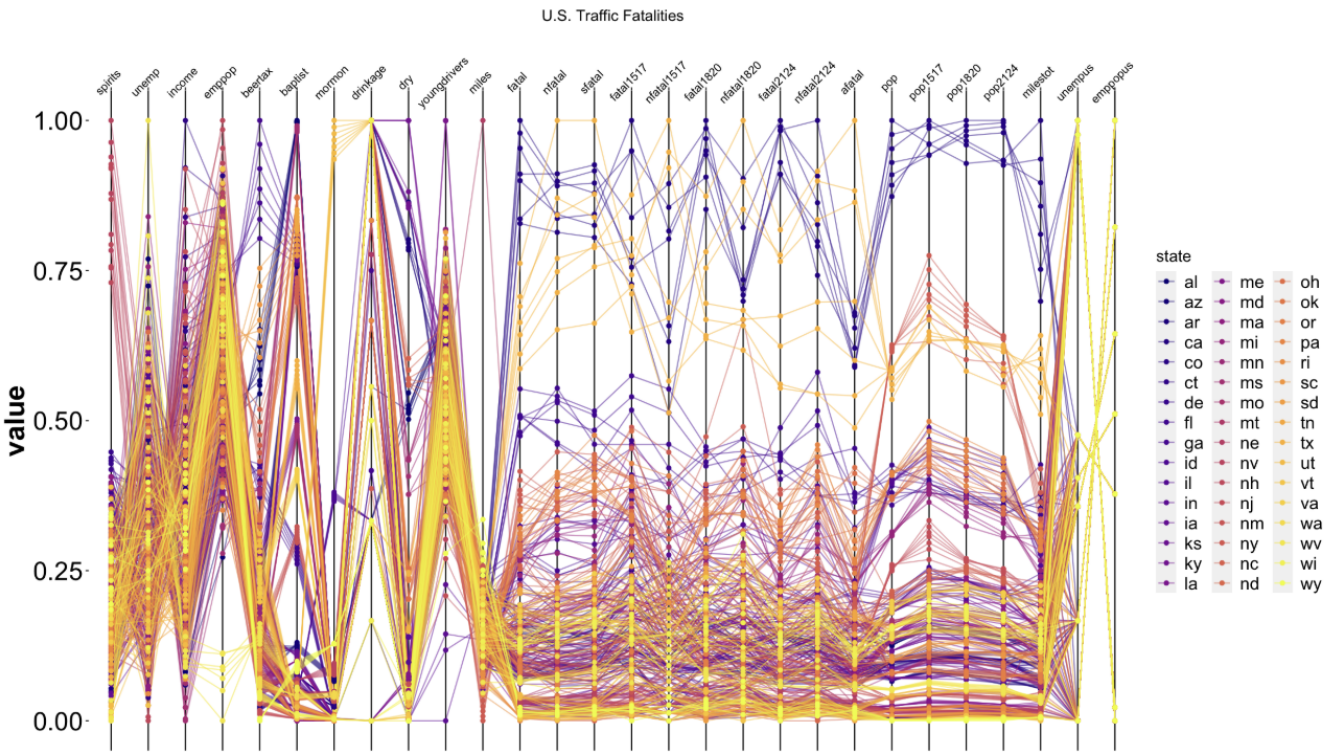

Describe all the problems that you can find with this chart.

Question 15:

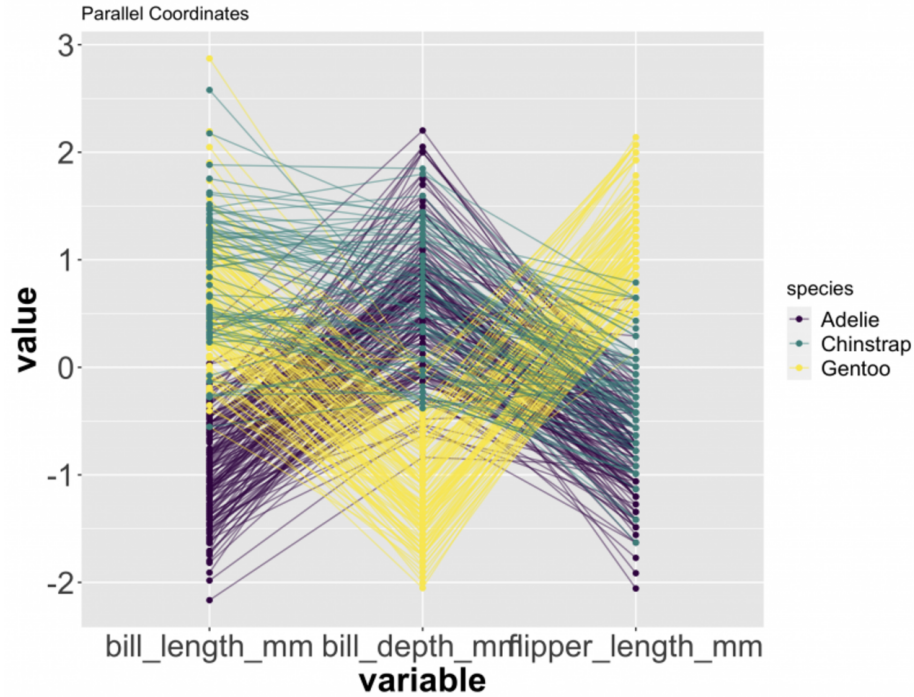

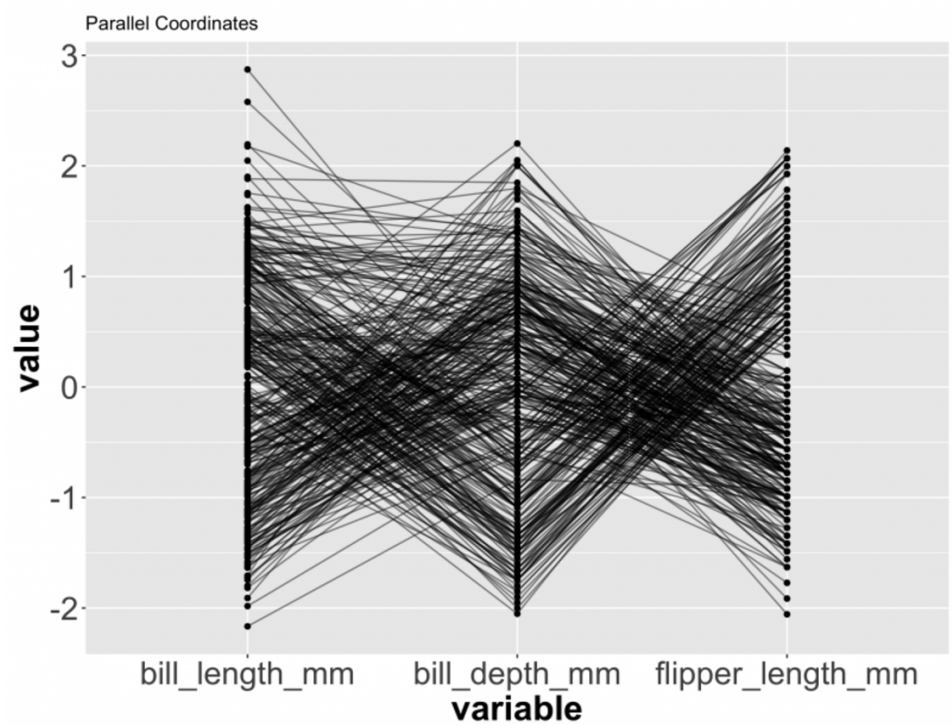

Which of the following charts is easier to read and why?

PCP Literacy Test using Bloom's Taxonomy by Anonymous is licensed under CC BY-NC-SA 4.0